Number line to 1,000

1

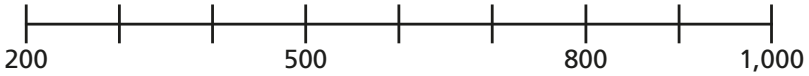

Complete the number line.

2 What numbers are the arrows pointing to?

a)

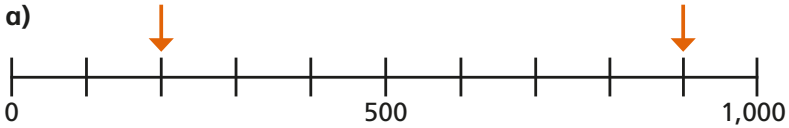

b)

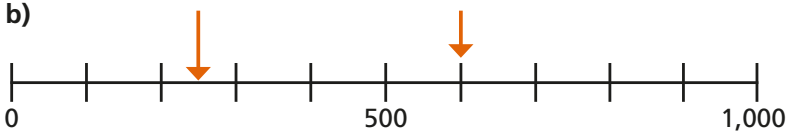

c)

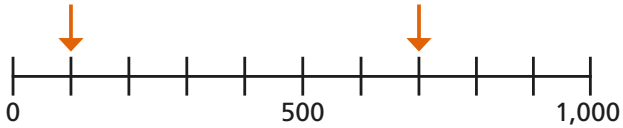

3

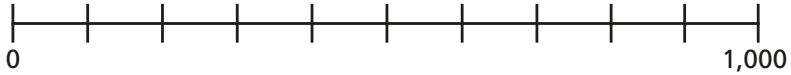

Write these numbers on the number line.

400 150 600 990

4

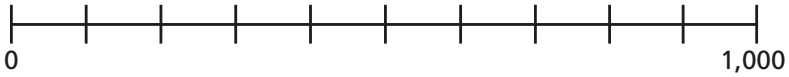

Here is a number line from 0 to 1,000

Label 500 and 750 on the number line.

5 Complete the number lines.

a)

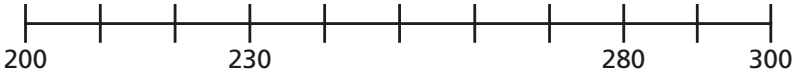

b)

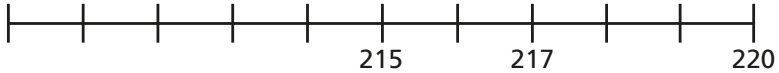

c)

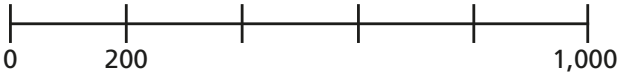

6

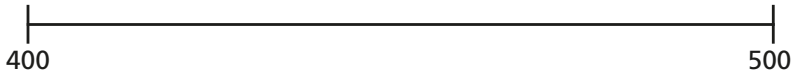

a) Label 470 on the number line.

b)

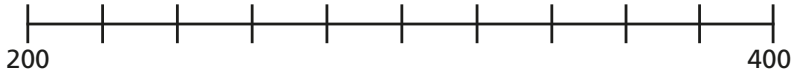

Label 280 on the number line.

© White Rose Maths 2019

4

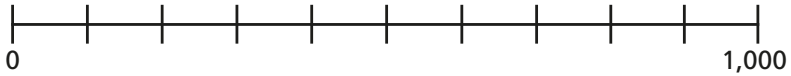

Here is a number line from 0 to 1,000

Label 500 and 750 on the number line.

5 Complete the number lines.

a)

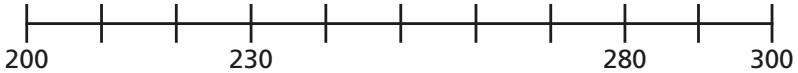

b)

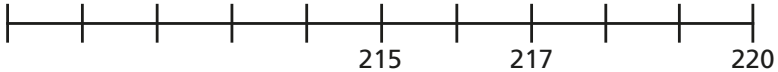

c)

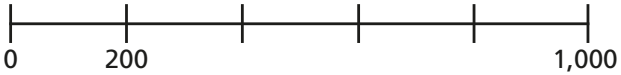

6

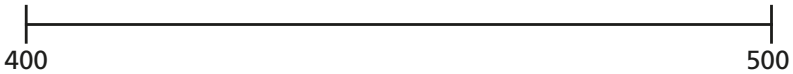

a) Label 470 on the number line.

b)

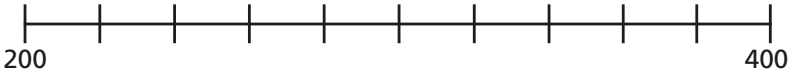

Label 280 on the number line.

7

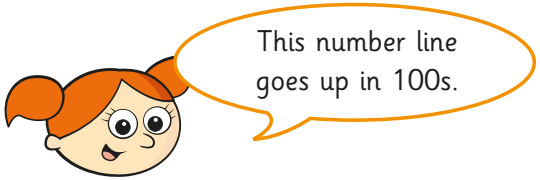

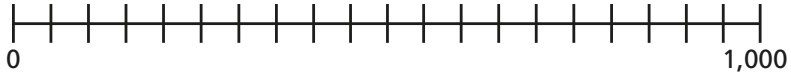

Is Alex correct? How do you know?

8 Draw an arrow to 785 on each number line.

a)

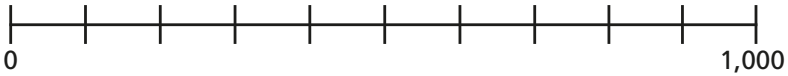

b)

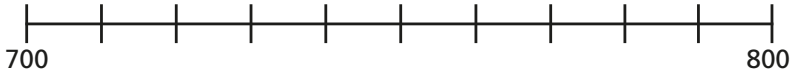

c)

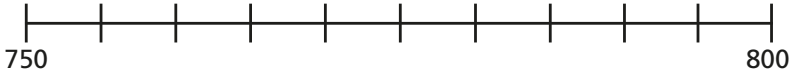

9

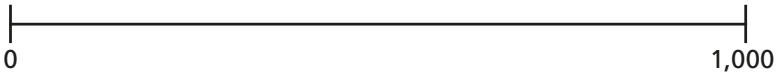

Estimate where these numbers go on the number line.

300 750 30 995

How did you do this? Talk about it with a partner.

© White Rose Maths 2019